1ねんせい

さくらんぼけいさん ひきざん ステップ 1（8）

ねん　　くみ　なまえ

(1) 13-6=　　10 3

(2) 17-8=　　10 7

(3) 14-7=　　10 4

(4) 11-2=　　10 1

(5) 12-6=　　10 2

(6) 16-8=　　10 6

(7) 12-5=　　10 2

(8) 11-6=　　10 1

(9) 15-9=　　10 5

(10) 11-9=　　10 1

(11) 17-9=　　10 7

(12) 14-8=　　10 4

(13) 12-3=　　10 2

(14) 18-9=　　10 8

(15) 16-9=　　10 6

(16) 11-4=　　10 1